Home learning

Year 2

1.3.21

St Matthew's Lockdown Home Reading Log

https://www.oxfordowl.co.uk/login/

Class Login :	
Class Password:	

Well done for all of your hard work! Send your home reading log back to your class teacher via dojo at the end of the week!

Date:	Book Title:	Pages Read:	Pupil's thoughts/comments:	Parent/Guardian Comments:

Phonics **Monday 01.02.21**

Alternative /sh/ sound Phoneme Spotter.

Underline/highlight the words with the digraph 'ci'.

A birthday is a special day!	The new football ground used artificial grass.
They had a magician at the children's party.	The food was delicious.
Jewels are precious stones.	I like to go for a facial massage at the spa.

Write 6 words that contain the digraph 'ci'

_____ _____

_____ _____

_____ _____

Write sentences with all of the words above:

1) _____

2) _____

3) _____

4) _____

5) _____

6) _____

COLD TASK

Adventure story 1.3.21

Write a story where the characters go on an adventure somewhere. Remember to make sure your story has a beginning, a middle and an ending. Don't forget to use punctuation, expanded noun phrases and conjunctions.

Monday 1.3.21

Name: _____ Class: _____ Date: _____

Worksheet 6

Drawing Shapes

1

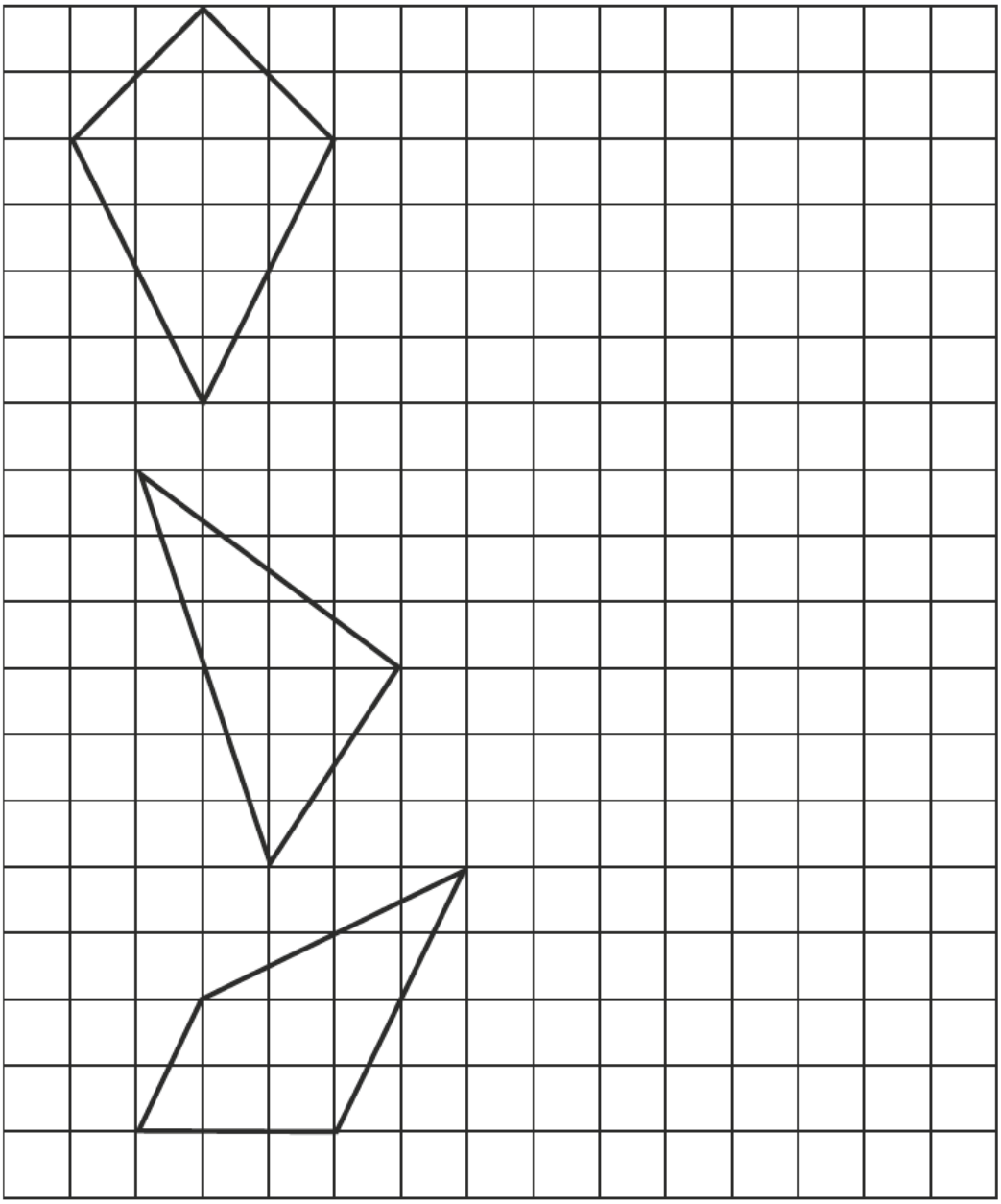

Copy these figures on the square grid below.

Monday 1.3.21

2

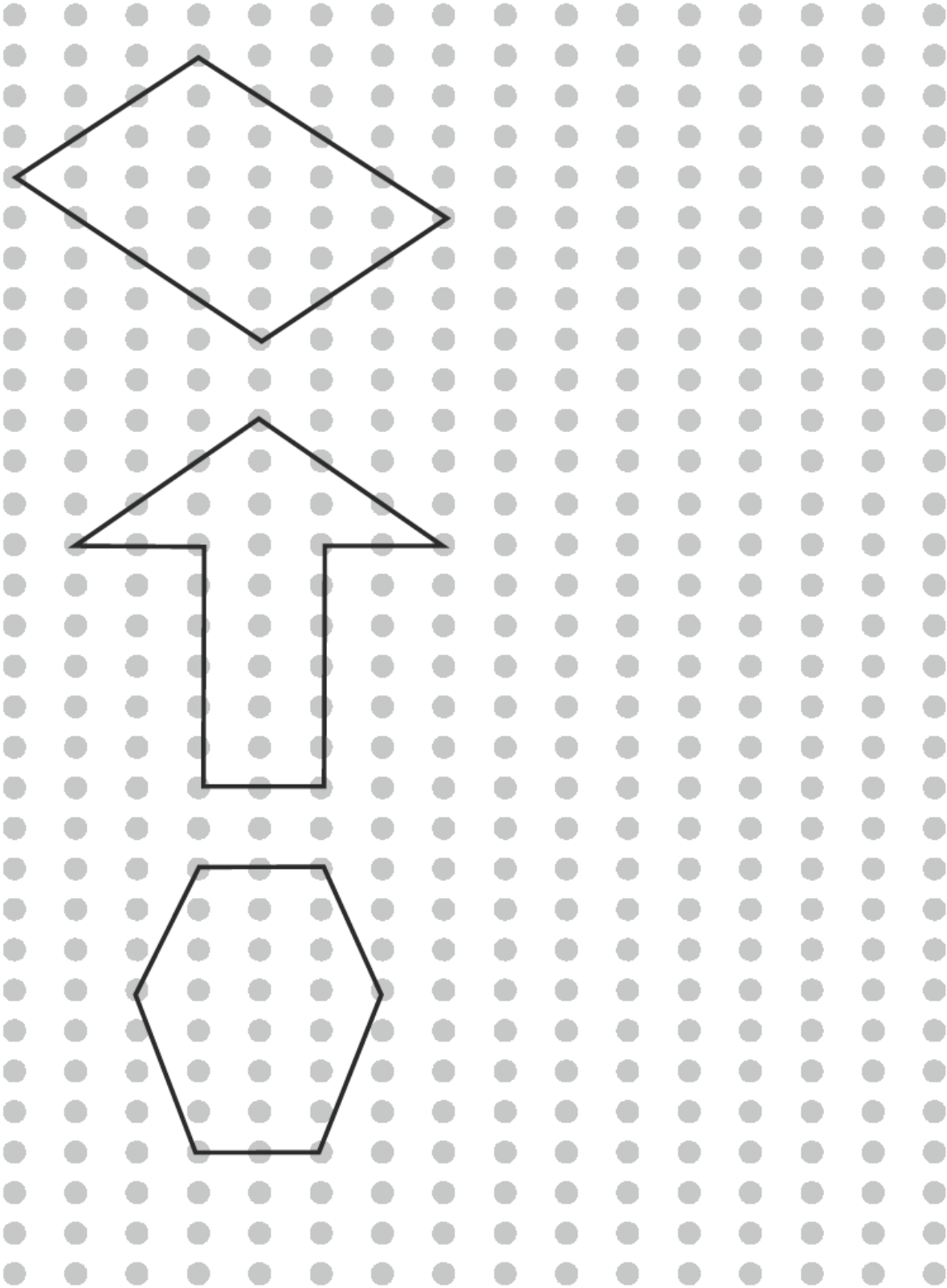

Copy these figures on the dot grid below.

R.E-Thanksgiving 1.3.21

Create a poster of all the things we give thanks to God for.

St Matthew's Reading for Pleasure Challenges

Key Stage One

Read with your favourite teddy. ☑

Read a nursery rhyme. Sing it loud! ☐

Read whilst wearing a silly costume. ☐

Can you make a den and read in it? ☐

Read in your pyjamas and slippers. ☐

Read in an unusual place! ☐

Read nice and cosy on the sofa. ☐

Read to an adult using a silly voice. Ask them to do a silly voice! ☐

Read whilst eating your breakfast. ☐

Read in the garden-wrap up warm! ☐

Read a book that makes you giggle. ☐

Read a book in the bath- be carefull ☐

Drop everything and Read 1.3.21

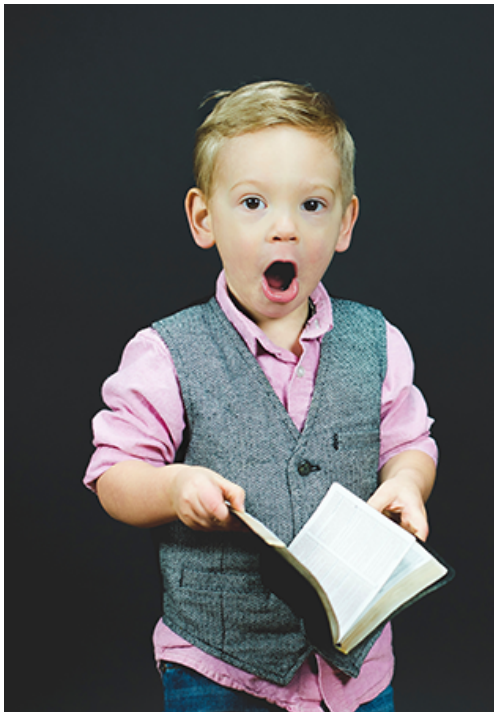

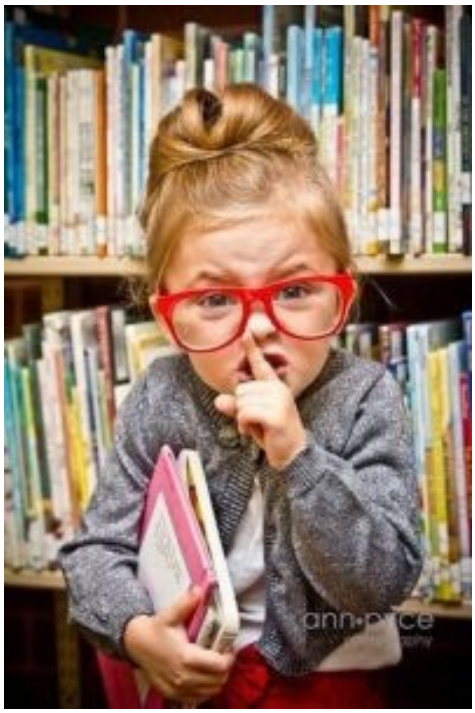

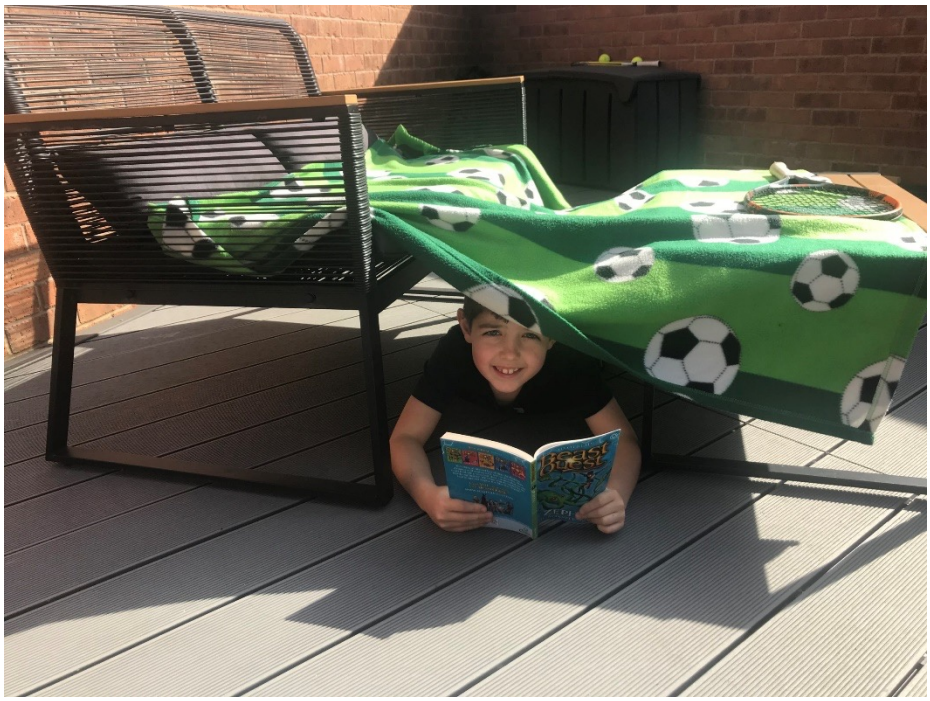

This week is reading for pleasure week so we would like you to choose a book and read your teachers a story. So it is time for you to be the teacher! You could grab your favourite teddy, make a reading den or dress up to read us your story if you wish. Send us a video of your story on dojos

Phonics Tuesday 02.02.21

ti as sh Words Cut and Stick

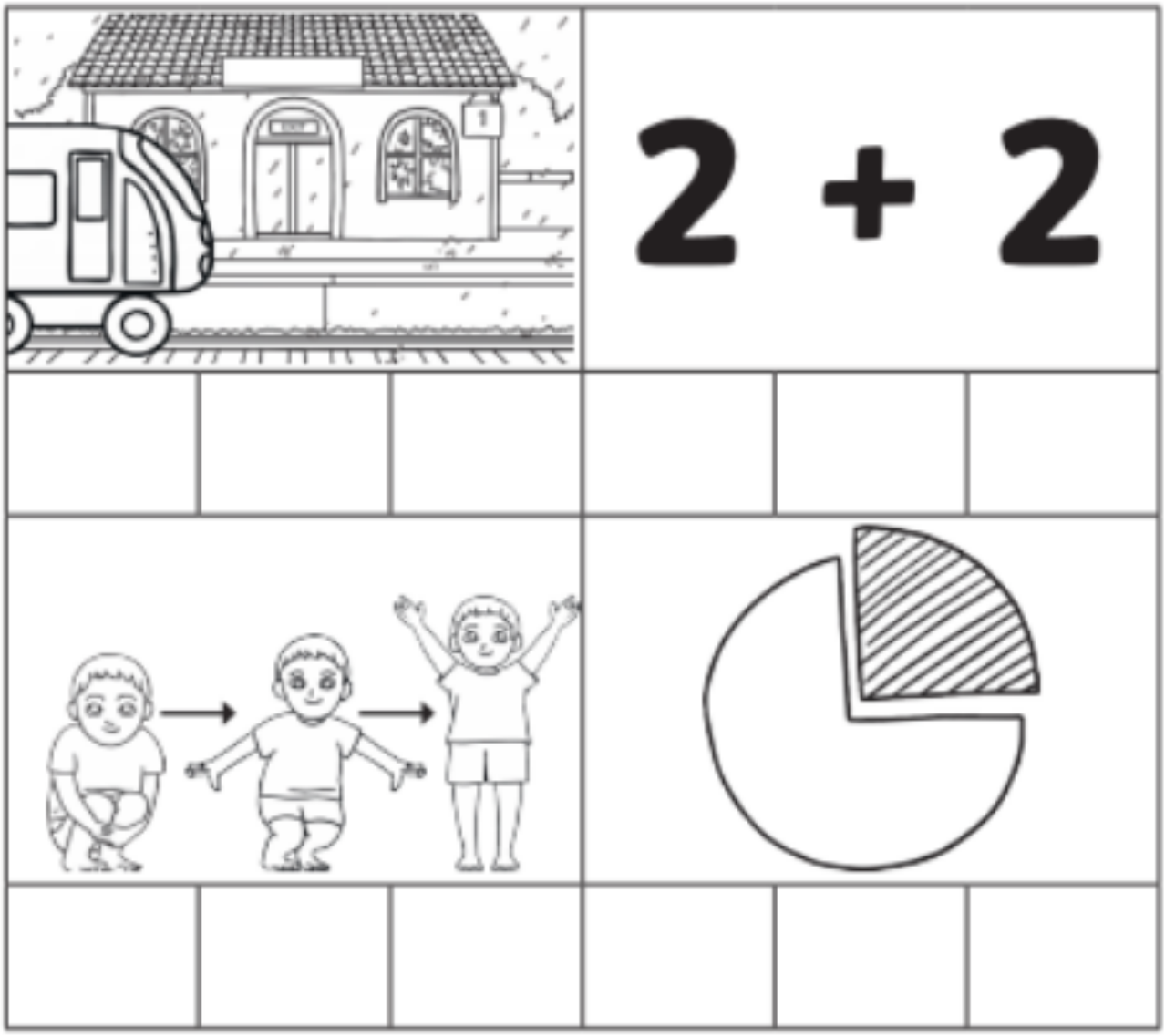

Cut and stick the letters to make the word for the picture in the box.

visit twinkl.com

sta	on	addi	ti	on	ac
frac	ti	ti	on	on	ti

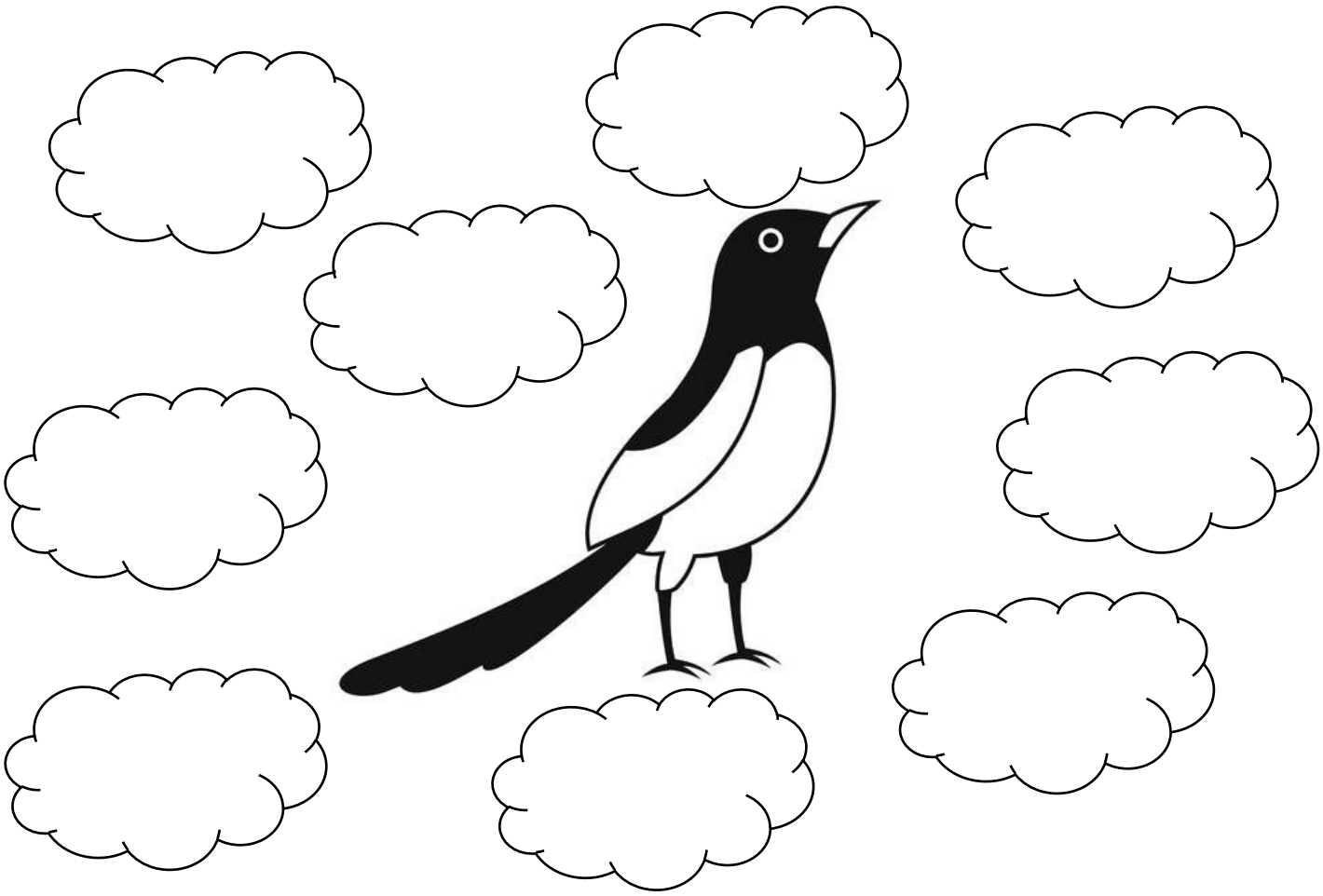

Grandpa's island – 2.3.21

Write down any interesting words that you hear in the story around the magpie. Choose 7 of the words and write a sentence for each word.

_____

_____

_____

_____

_____

_____

_____

_____

_____

Tuesday 2.3.21

Worksheet 7

Making Patterns

1 What is the missing shape?
Circle the missing shape in the box.

(a)

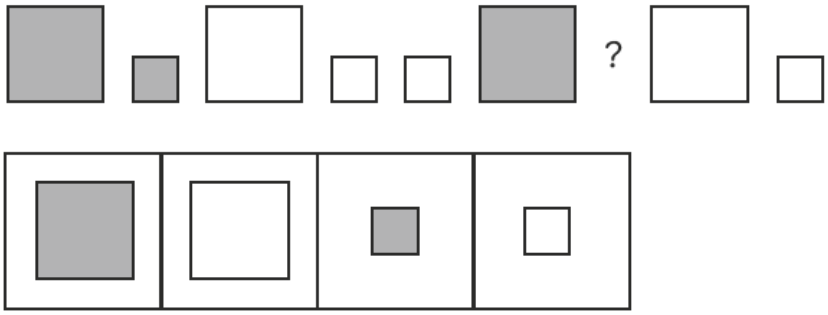

(b)

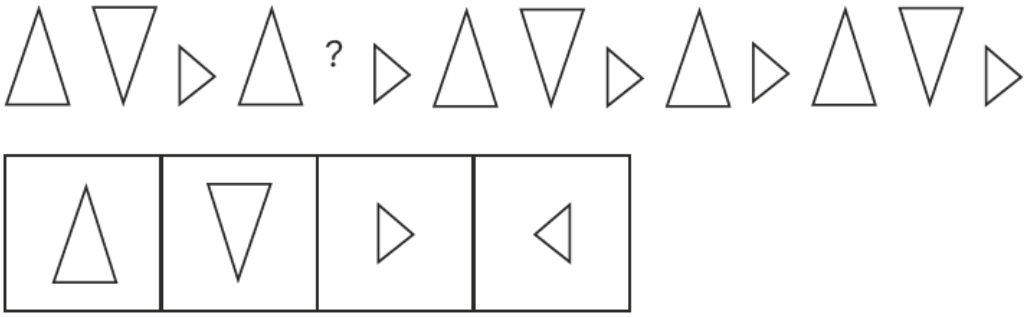

(c)

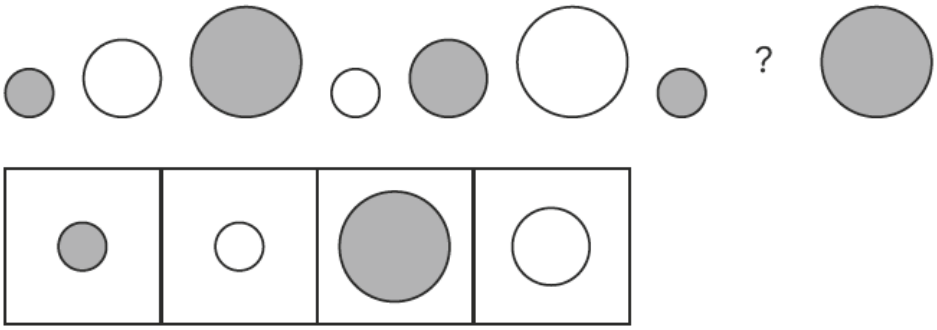

2 What shape comes next in the pattern?
Draw the shape in the box.

(a)

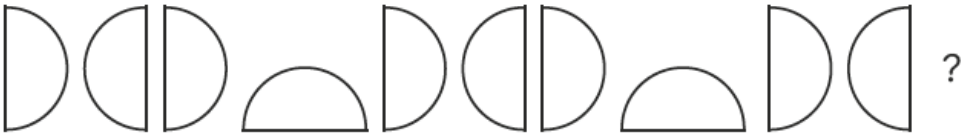

?

(b)

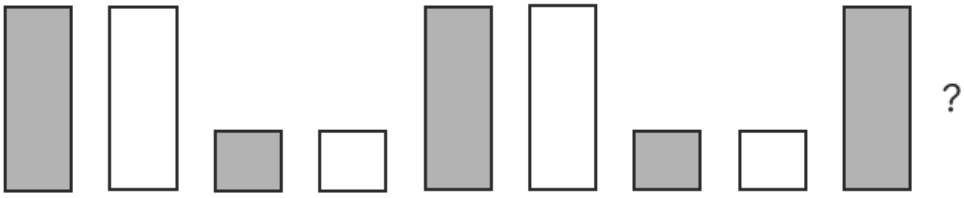

?

(c)

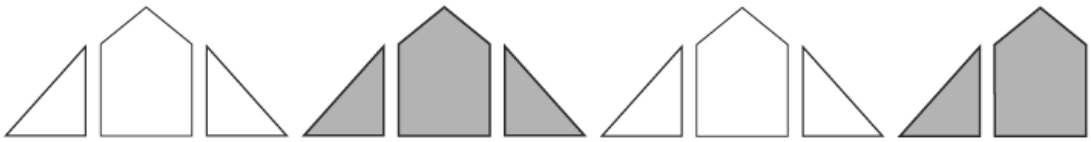

?

Extreme reading competition 2.3.21

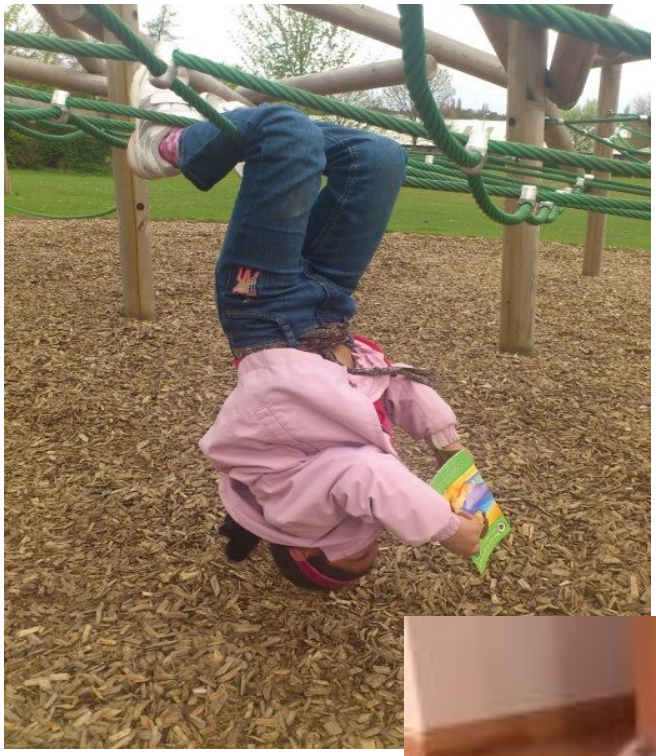

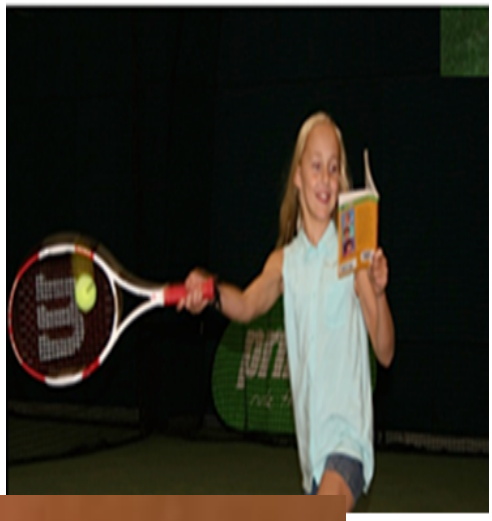

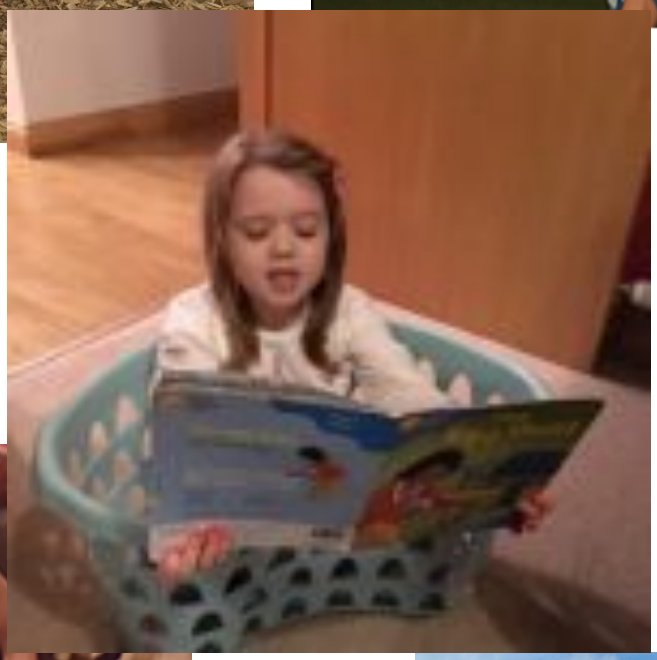

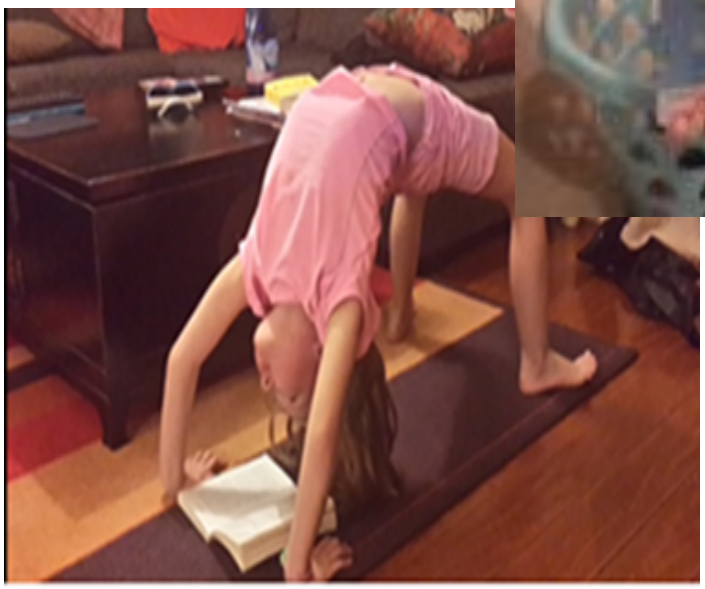

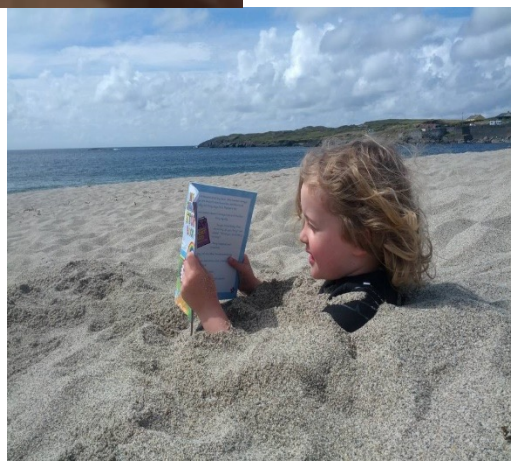

Take a photo of yourself reading in the most unusual or exciting place. The most unusual reading photo will be chosen as the winner and will earn 50 dojos!

Reading for pleasure 2.3.21

Create a new best friend for the main character in your favourite book. Draw them and describe them.

Phonics **Wednesday 03.02.21**

Alternative /sh/ sound Phoneme Spotter.

Underline/highlight the words with the letter 's'.

I like sugar in my tea.	Are you sure you want to do that?
Pirates like to follow a treasure map.	I measure using a ruler.
Asia is a continent.	It is a pleasure to meet you.

Write 6 words that contain the letter 's'

_____ _____

_____ _____

_____ _____

Write sentences with all of the words above:

1) _____

2) _____

3) _____

4) _____

5) _____

6) _____

Comprehension 3.3.21

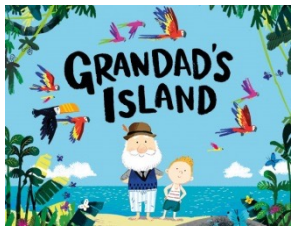

1. What did Syd find at the far end of the attic?

_____

2. How do you think Syd felt standing on the deck of the ship?

_____

3. What does lurched mean?

_____

4. Why do you think the island was the most perfect place?

_____

_____

5. How would you describe their journey?

_____

6. What do you think happened to granddad?

_____

_____

Wednesday 3.3.21

Name: _____ Class: _____ Date: _____

Worksheet 8

Describing Patterns

1 What is the 15th shape?
Look at the pattern and circle the 15th shape in the box.

(a)

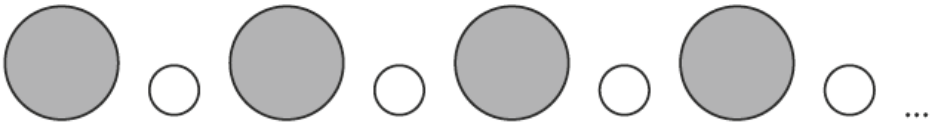

1st

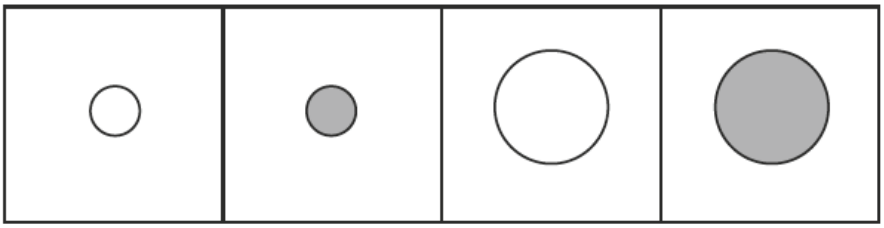

(b)

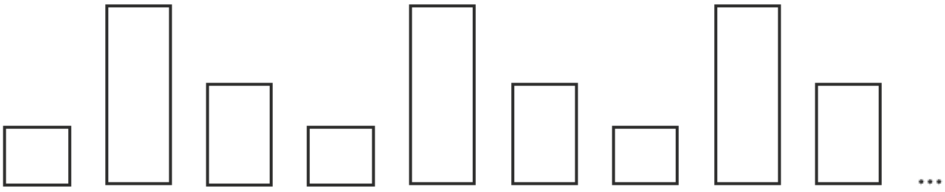

1st

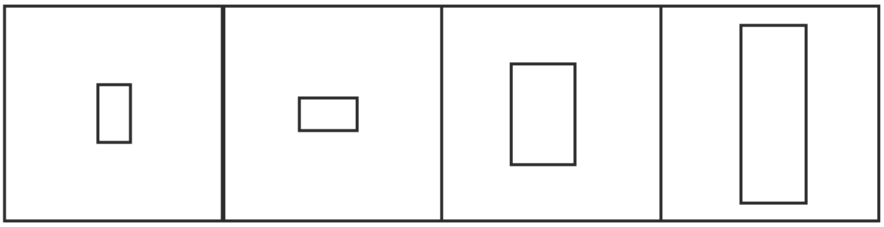

(c)

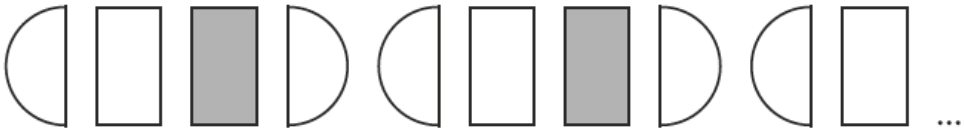

1st

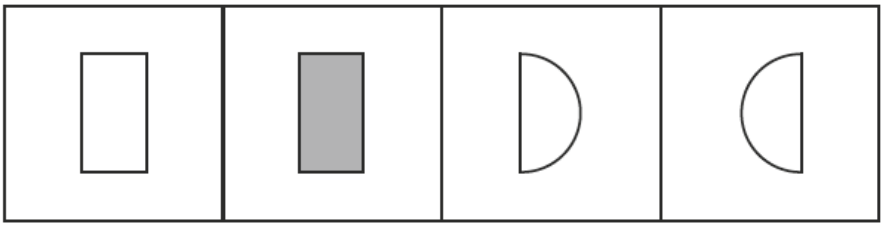

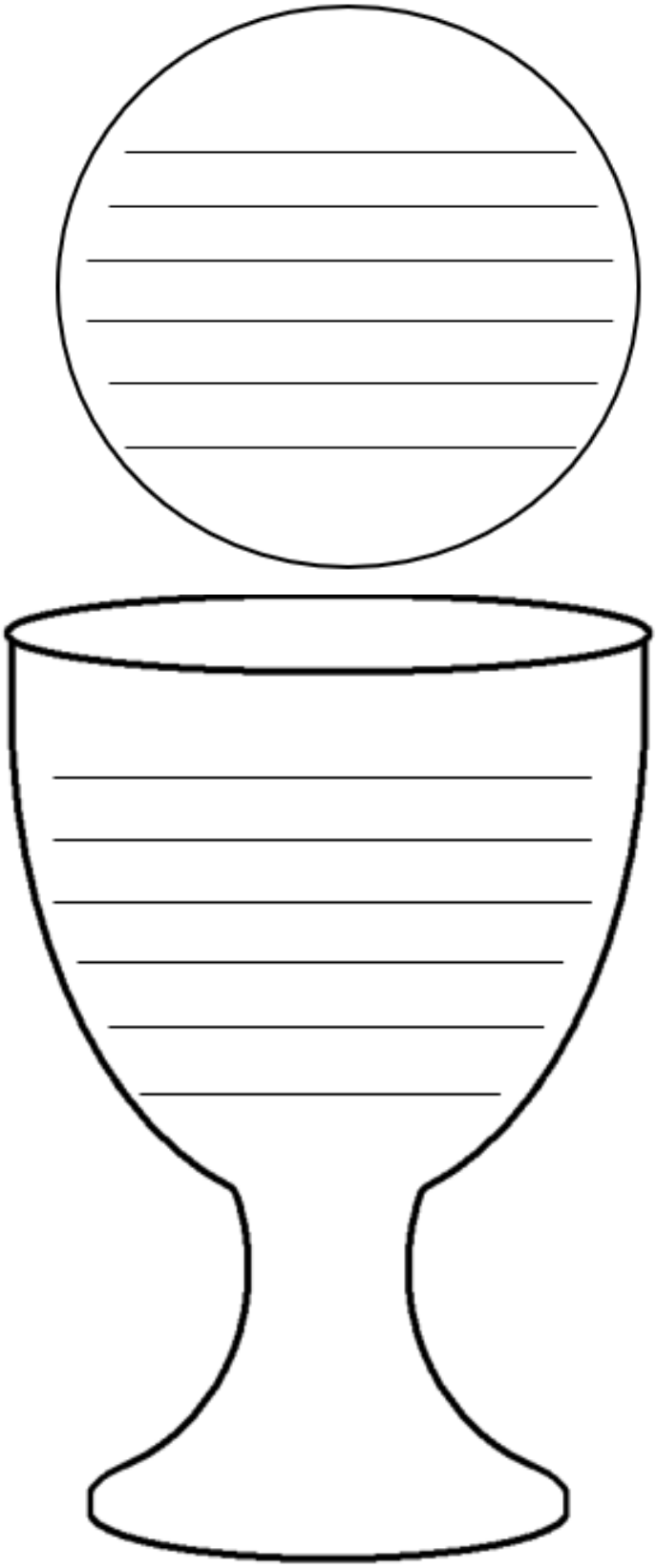

R.E. -Thanksgiving 3.3.21

We have now finished our thanksgiving topic. We would like you to write down what you have remembered from the topic.

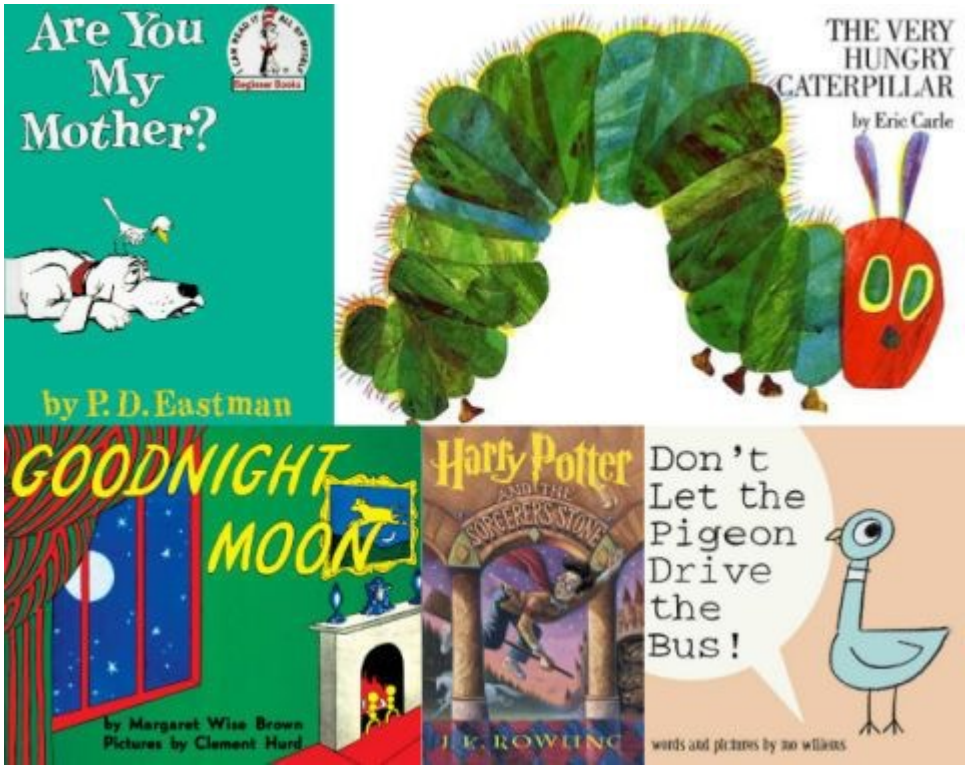

Reading for pleasure 3.3.21

Today we would like you to create a video advert of your favourite book. Try and persuade us to read your favourite book by telling us about it and give us reasons for why we should read it. Tell us about the characters and what the best thing about your book is.

Phonics **Thursday 04.02.21**

Alternative /sh/ sound Phoneme Spotter.

Underline/highlight the words with the digraph 'ss'.

My passion is to be an artist.	The astronaut is on a mission to Mars.
Please, can I have a tissue to blow my nose?	It is time for our phonics session.
Do you have an issue with your car?	I can assure you it is safe.

Write 6 words that contain the digraph 'ss'

_____ _____

_____ _____

_____ _____

Write sentences with all of the words above:

1) _____

2) _____

3) _____

4) _____

5) _____

6) _____

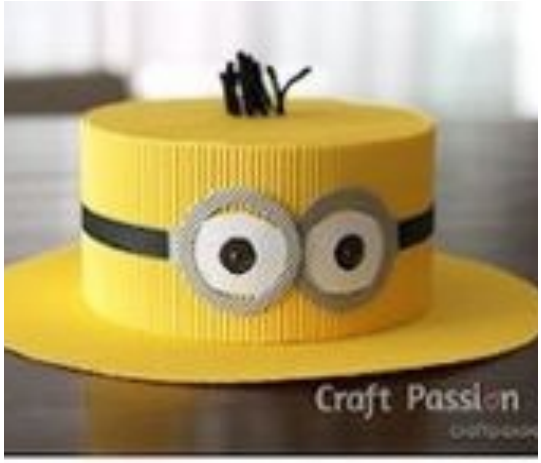

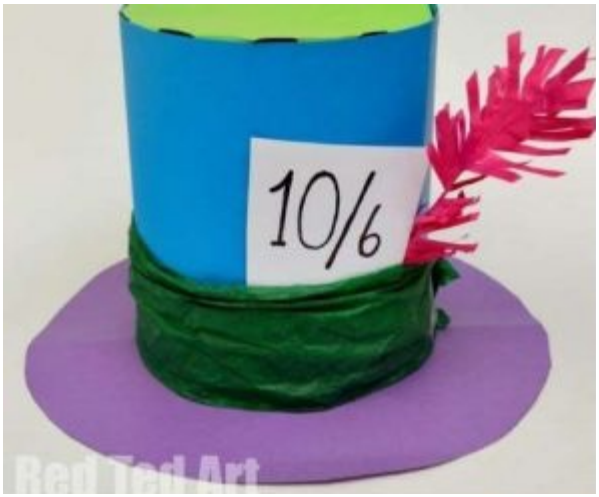

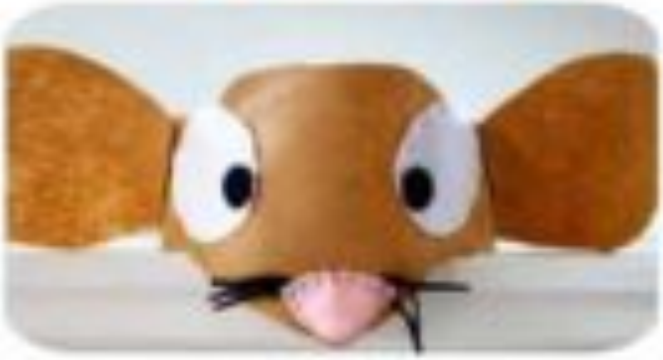

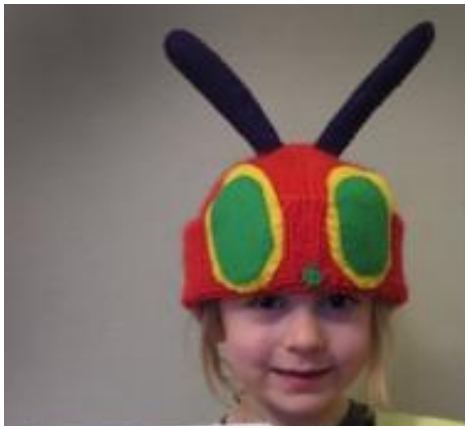

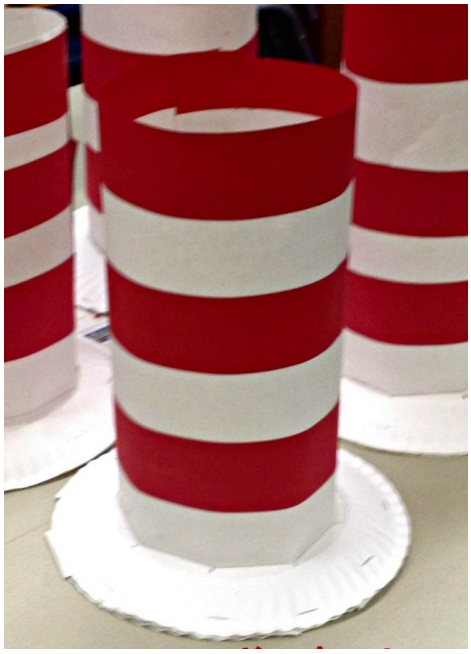

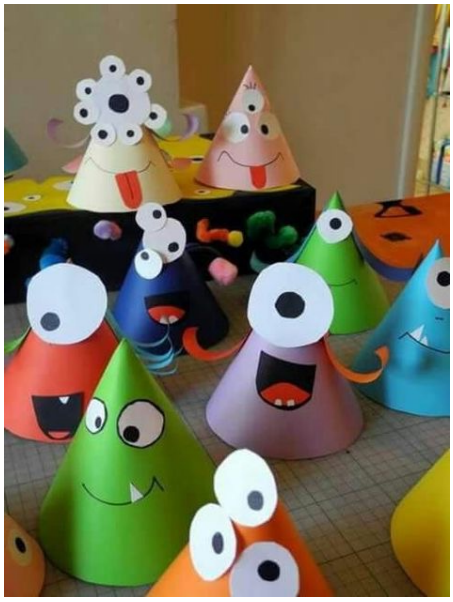

World book day 4.3.21

Create a character or book themed hat for World book day. We can't wait to see your hats so get creative and get making!

Thursday 4.3.21

Worksheet 9

Moving Shapes

1

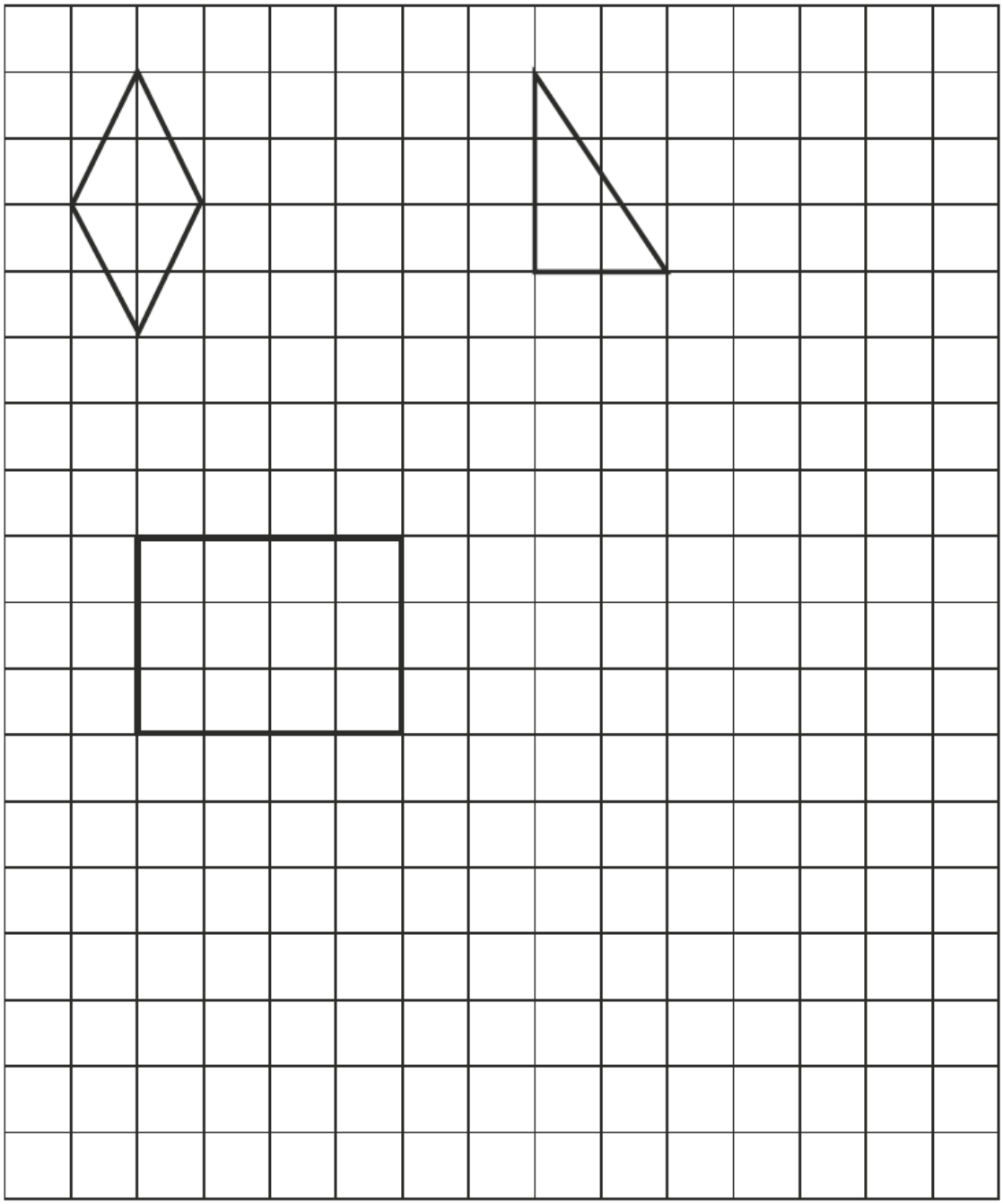

Move the shapes below, 5 steps to the right and 3 steps down. Draw the shapes at their new positions.

Thursday 4.3.21

2

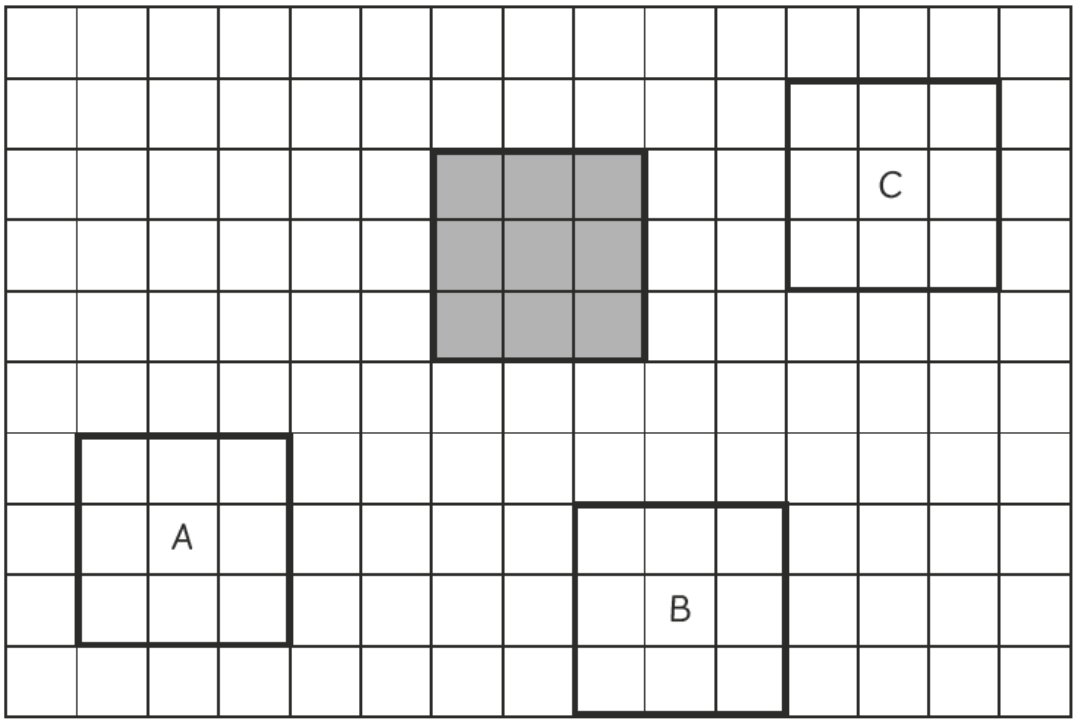

Describe how the shaded square moves to square A, B and C.

square A

square B

square C

Geography 4.3.21

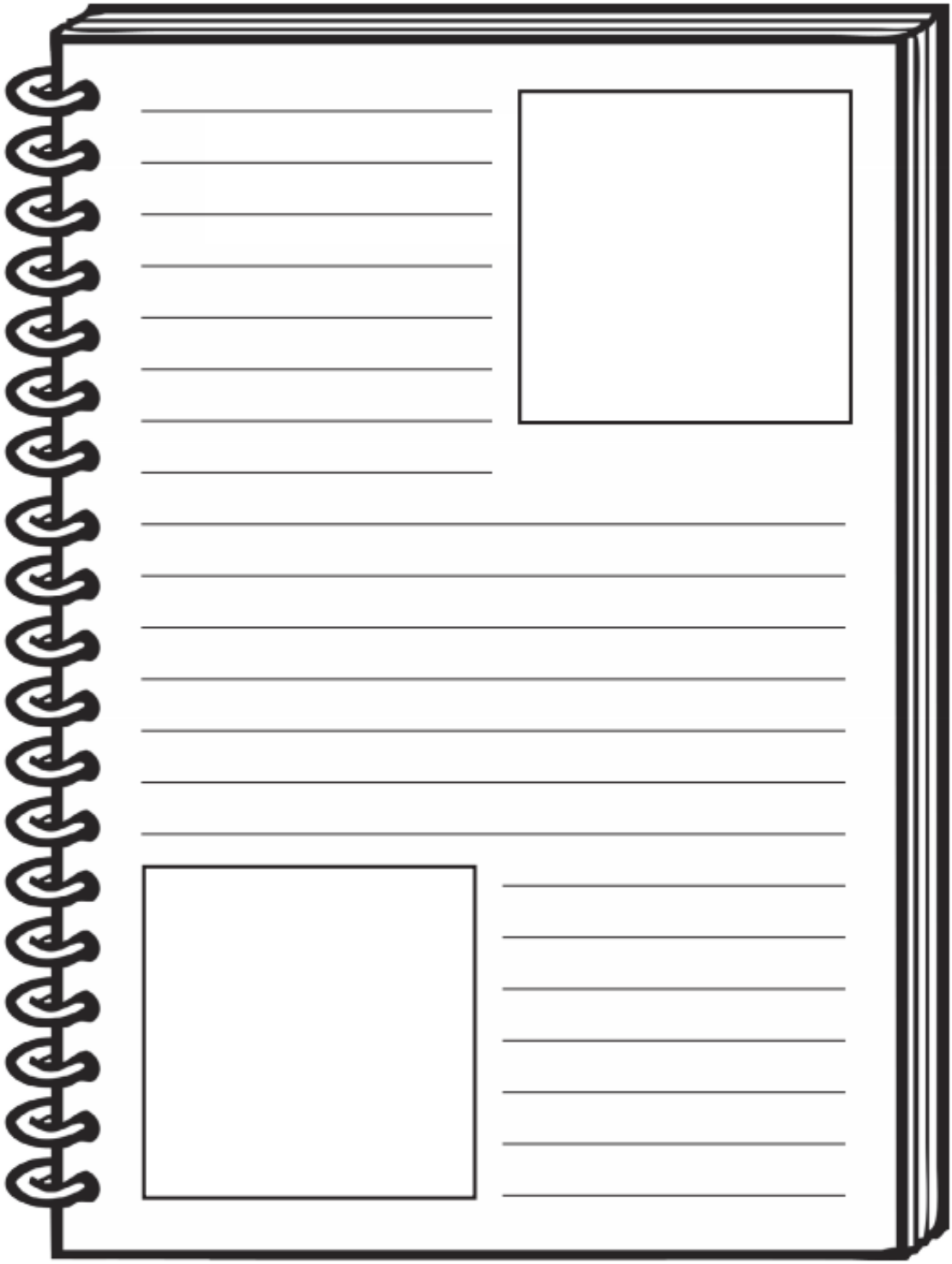

Write a diary entry describing your journey to Kenya

Reading for pleasure 4.3.21

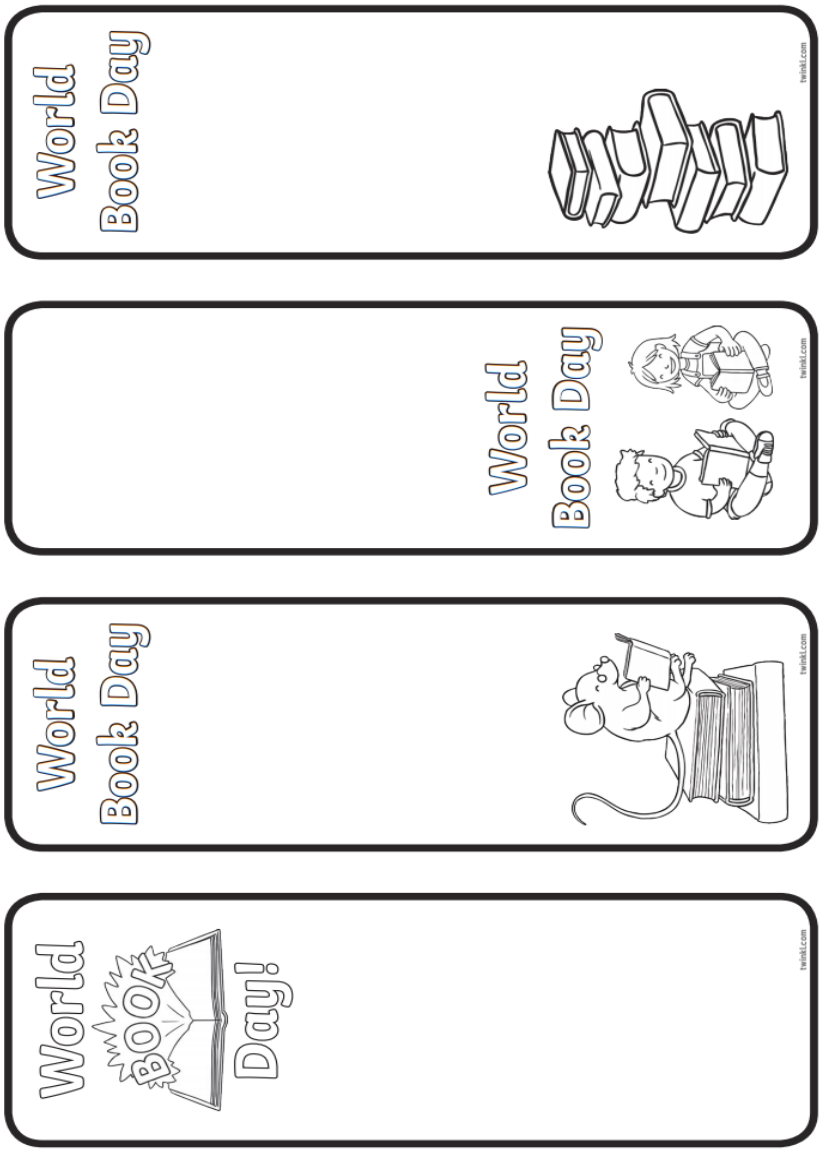

Deign your own bookmark to use when you are reading.

Phonics

Friday 5.3.21

Phase 5 Alternative Spellings for sh

There are different ways to spell the 'sh' sound.

Can you spot words below with each of the different spellings?

Fill in your key with a different colour for each spelling and then colour in the picture.

Key

sh ◯ ci ◯ ti ◯ ch ◯ ss ◯ s ◯

chef	machine	Charlotte	Michelle	sure
sugar	potion	official	precious	ancient
passion	tissue	pressure	mission	station
motion	shop	shoe	short	special
	musician	delicious	emotion	

Character description 5.3.21

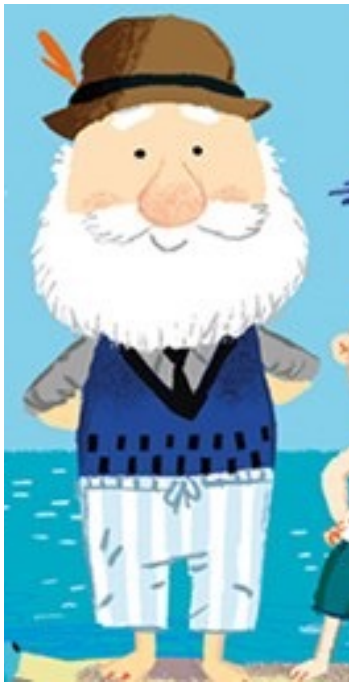

Write a description of grandpa from the story. Remember to use expanded noun phrases, conjunctions and punctuation,

Friday 5.3.21

Name: _____ Class: _____ Date: _____

Worksheet 10

Turning Shapes

1

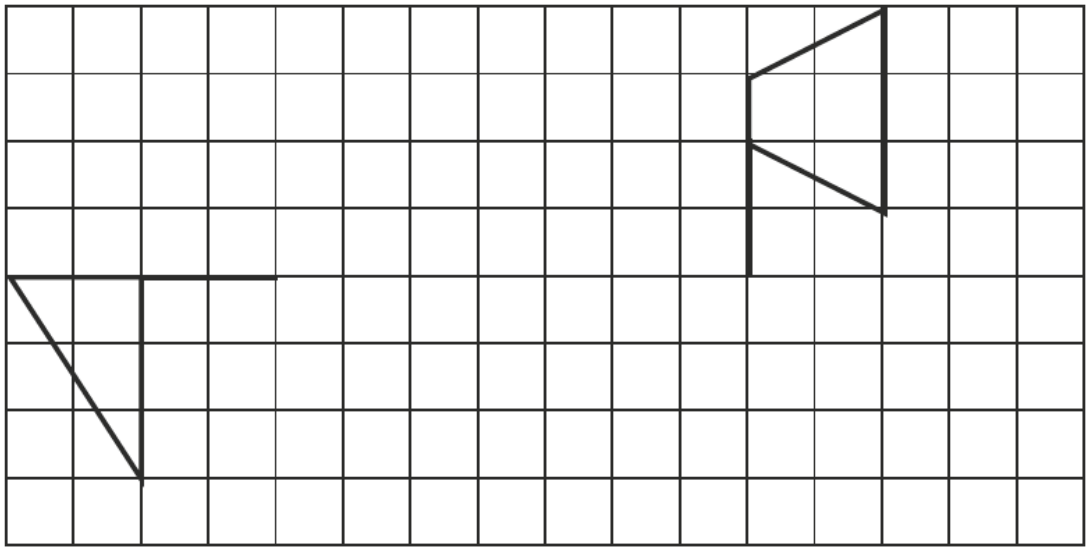

Move the flags below clockwise by a quarter turn and then clockwise by half a turn. Draw the flags at their two new positions.

2

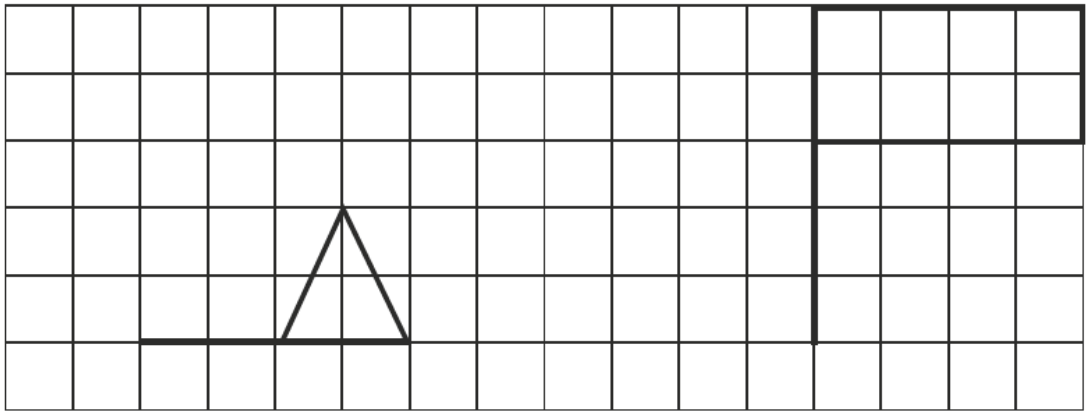

Move the flags below anticlockwise by a quarter turn. Draw the flags at their new positions.

Friday 5.3.21

3

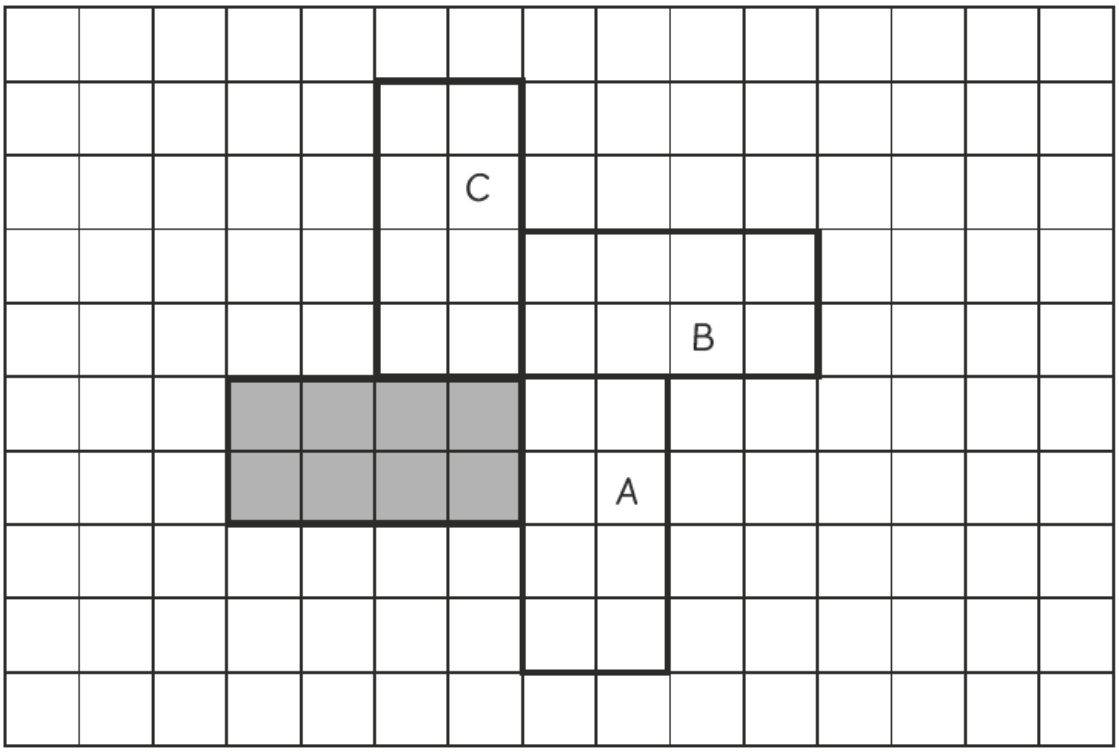

Each rectangle A, B and C is made by turning the shaded rectangle. Describe how the shaded rectangle is moved.

rectangle A

rectangle B

rectangle C

Friday 05.03.21

Piece 2- Being Relaxed

Rank the pictures from the least relaxed to the most relaxed.

Least relaxed | Most relaxed

How are they feeling here?

_____

_____

How are they feeling here?

_____

_____

What do you notice about the change in continuum?

_____

I can show or tell you what relaxed means and I know some things that make me feel relaxed and some that make me feel stressed

I can tell you when a feeling is weak and when a feeling is strong

TINT BOX - To improve next time I .....

.....

.....

.....

Reading for pleasure

Friday 5.3.21

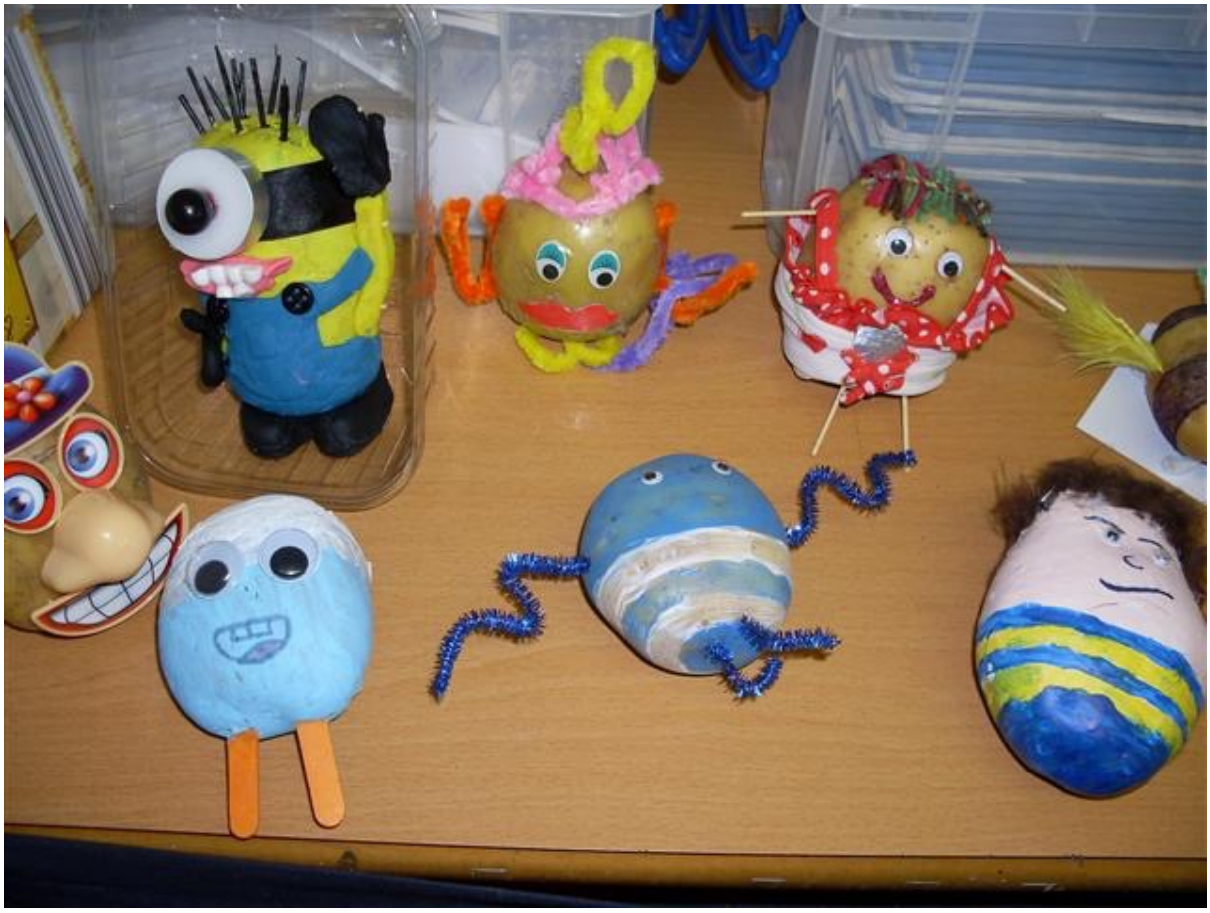

Just for fun-Why not decorate a potato or an egg as a character from a book. Don’t forget to send us your photos on dojos.